1/ Pour chaque figure, colorie la partie qui correspond à la fraction donnée. Puis indique le nombre de partie(s) entière(s) et la fraction.

1-

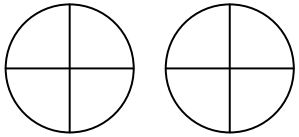

$\frac{6}{4}$ **= 1 +.....** $\frac{2}{4}$

2-

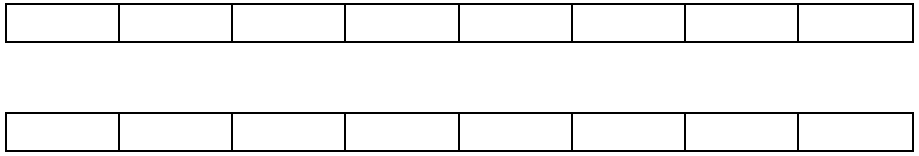

$\frac{13}{8}$ **= ……..**

3-

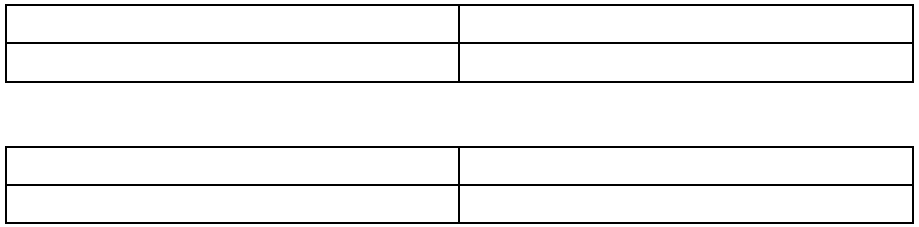

$\frac{7}{4}$ **= ……..**

4-

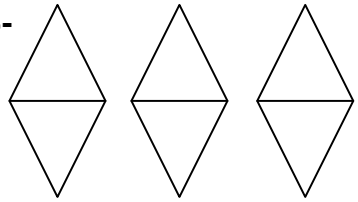

$\frac{9}{2}$ **= ……..**

1/ Pour chaque figure, colorie la partie qui correspond à la fraction donnée. Puis indique le nombre de partie(s) entière(s) et la fraction.

1-

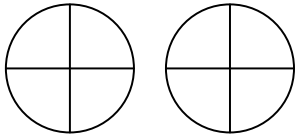

$\frac{6}{4}$ **= 1 +.....** $\frac{2}{4}$

2-

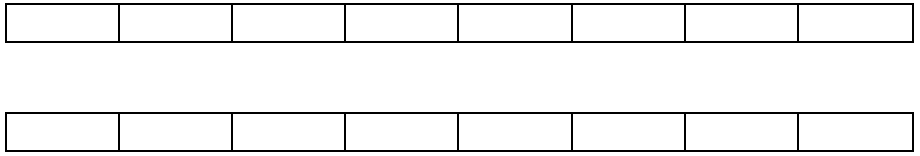

$\frac{13}{8}$ **= ……..**

3-

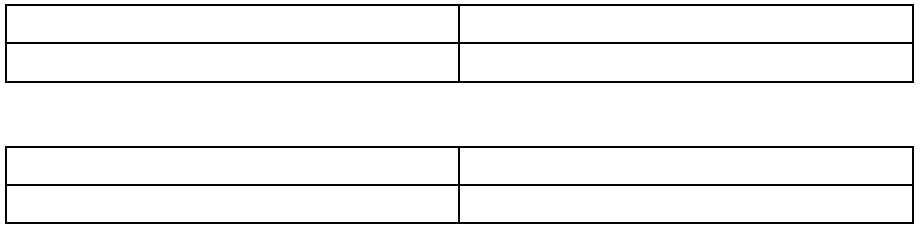

$\frac{7}{4}$ **= ……..**

4-

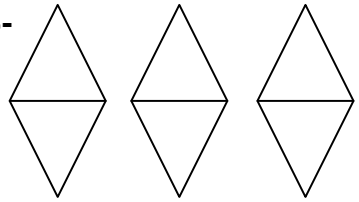

$\frac{9}{2}$ **= ……..**